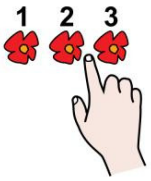

Vamos a contar

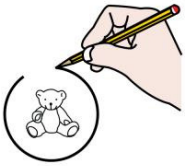

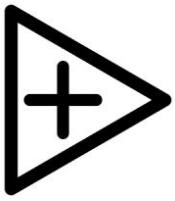

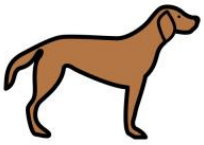

RODEA LOS PERROS

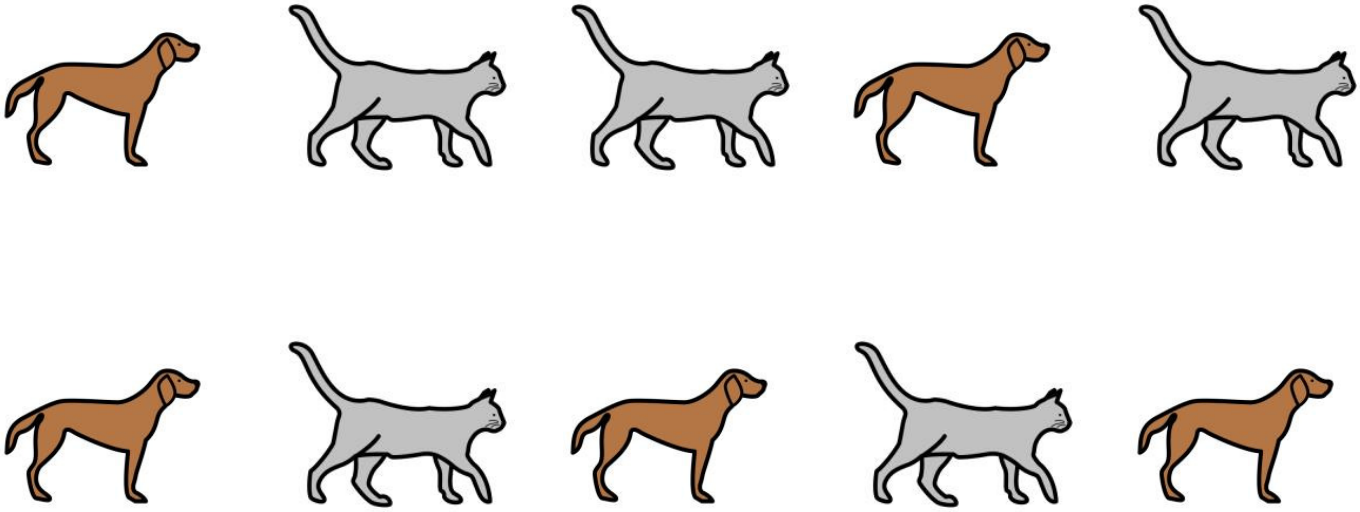

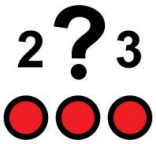

¿CUÁNTOS HAY?

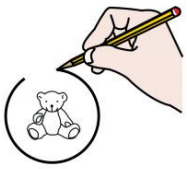

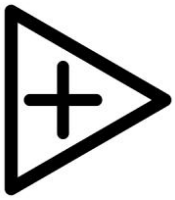

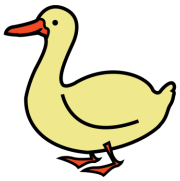

RODEA LOS PATOS

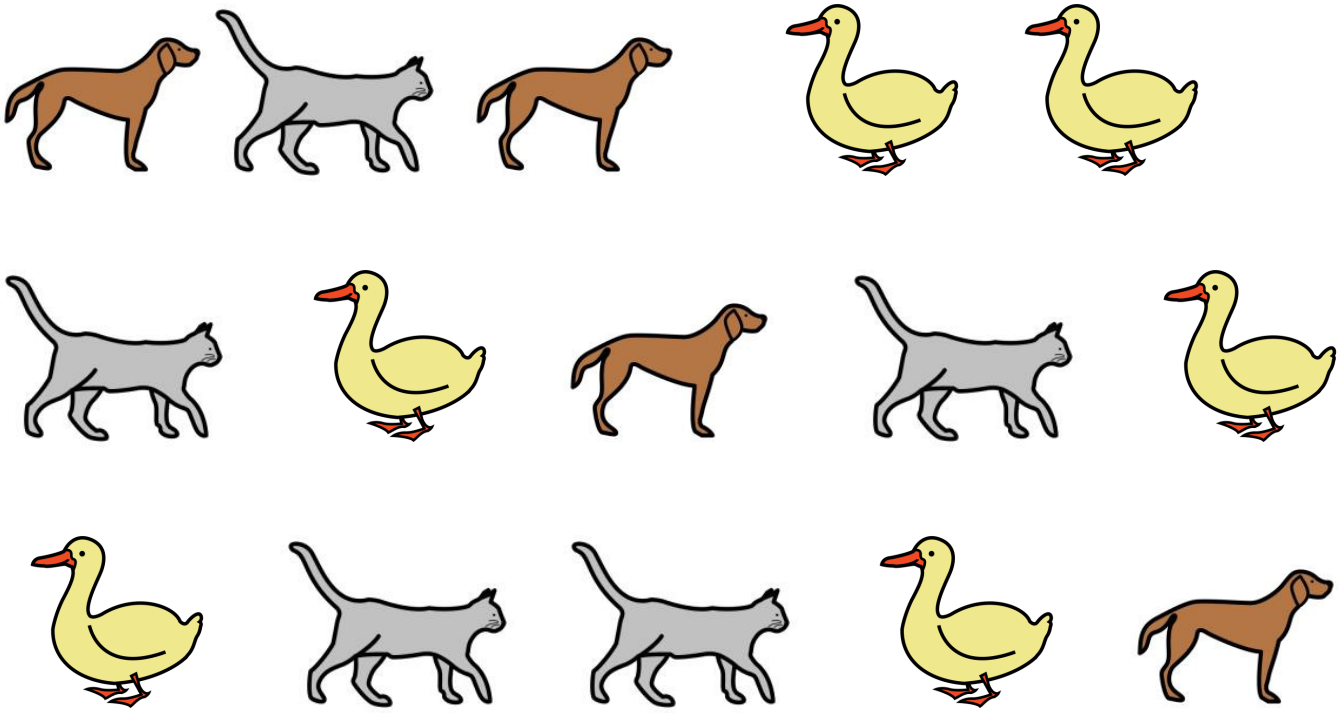

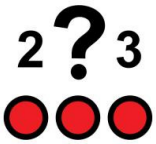

¿CUÁNTOS HAY?

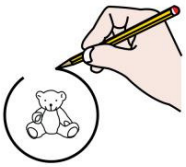

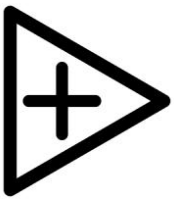

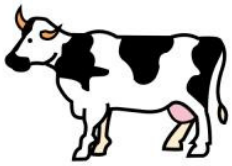

RODEA LAS VACAS

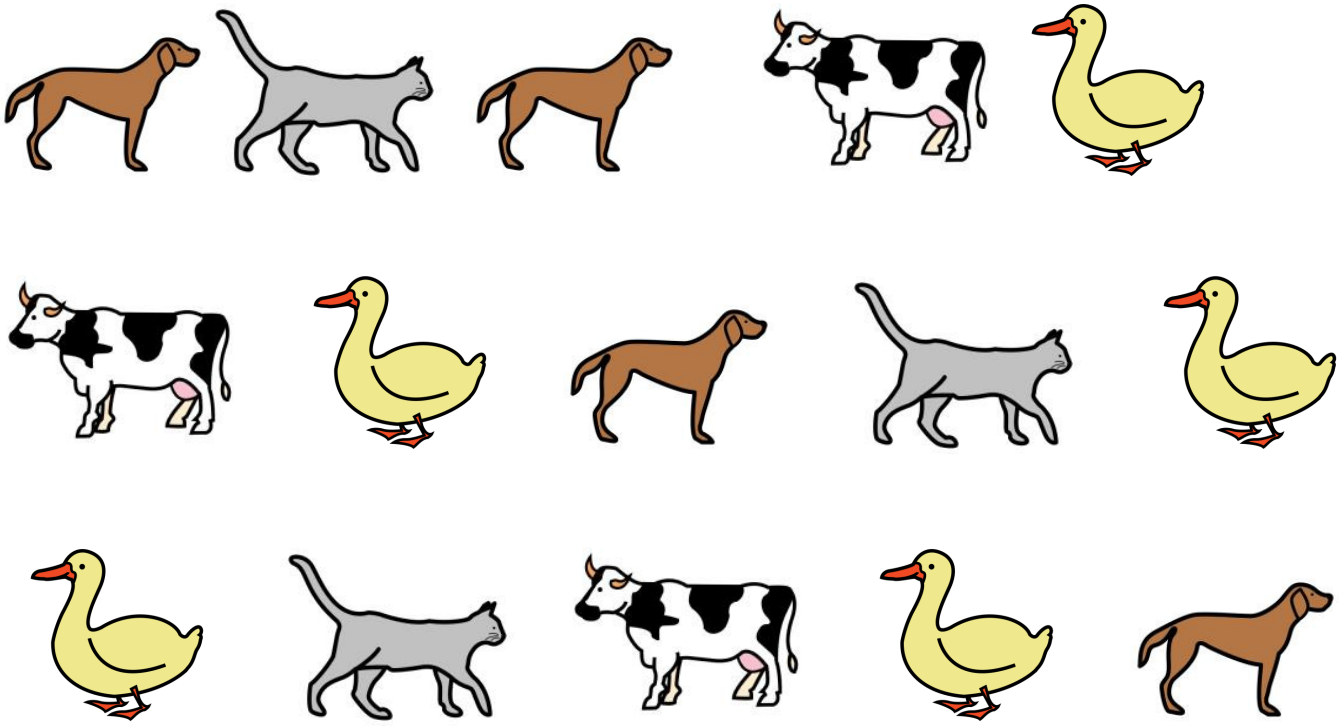

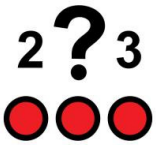

¿CUÁNTOS HAY?

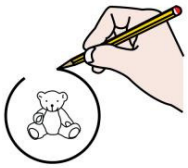

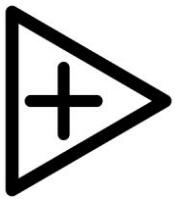

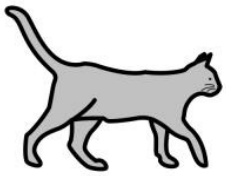

RODEA LOS GATOS

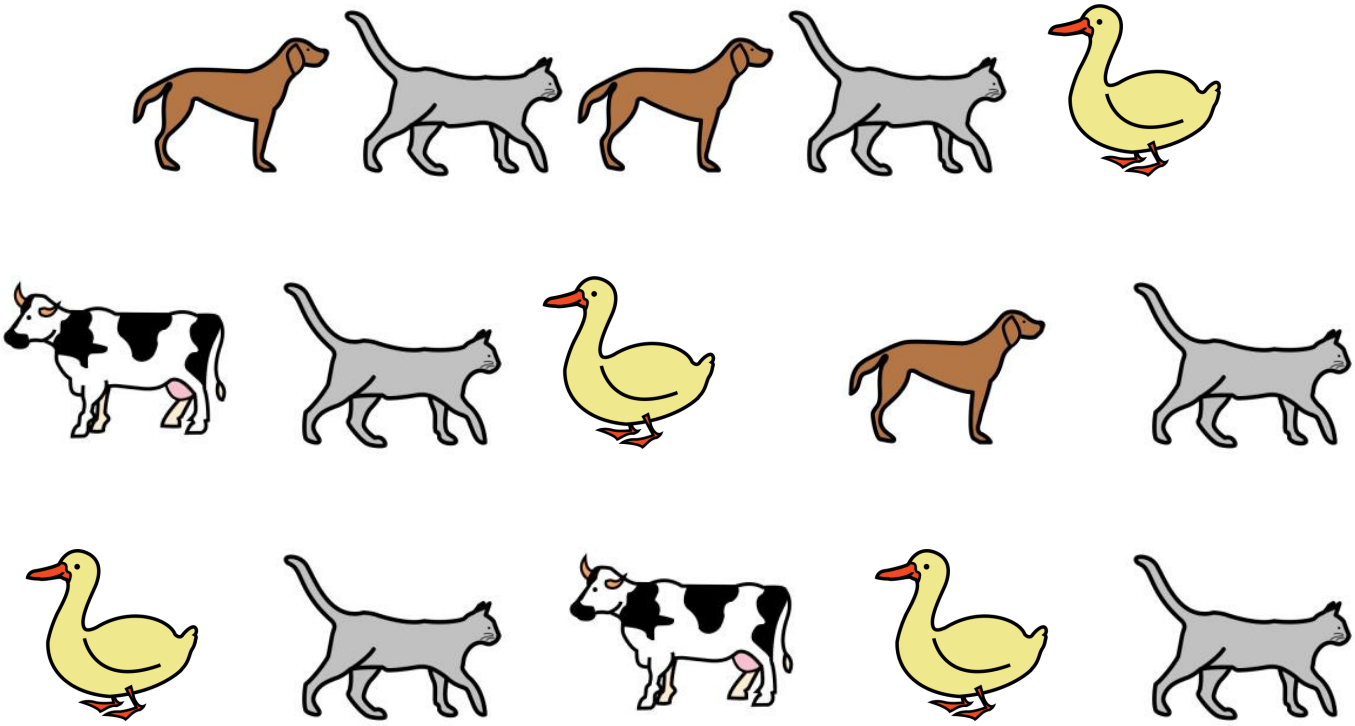

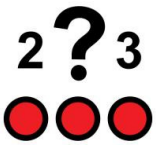

¿CUÁNTOS HAY?

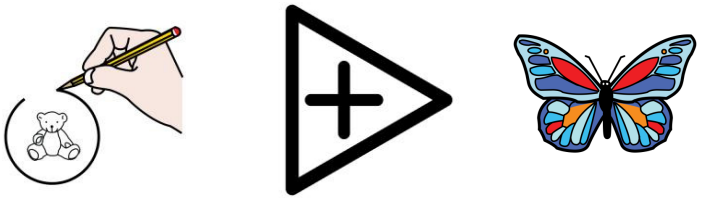

RODEA LAS MARIPOSAS

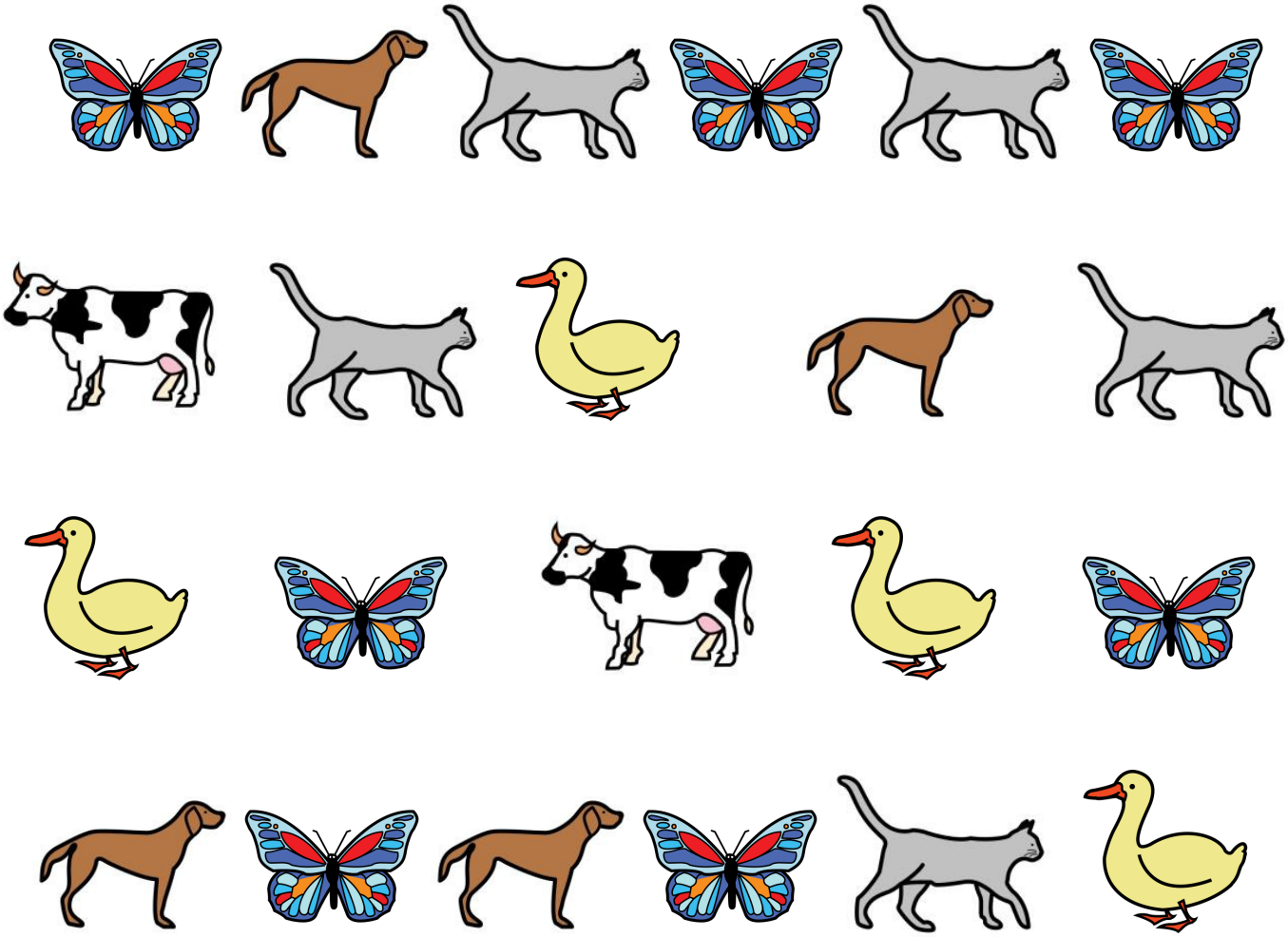

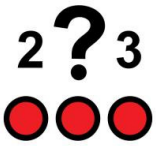

¿CUÁNTOS HAY?

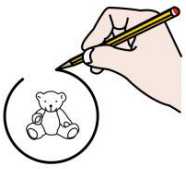

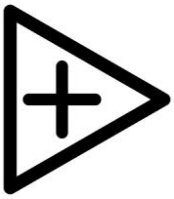

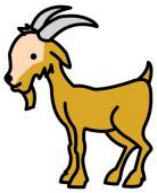

RODEA LAS CABRAS

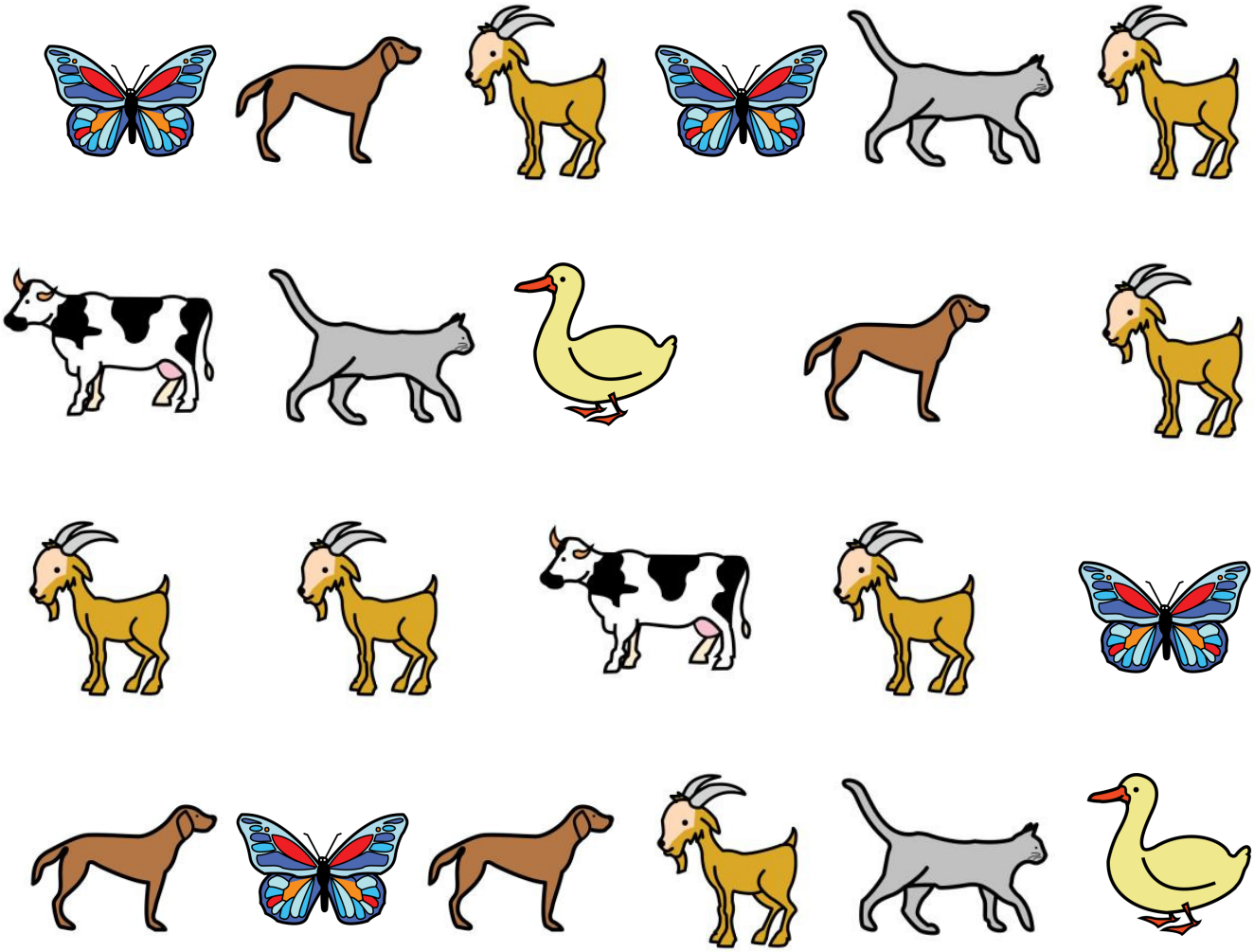

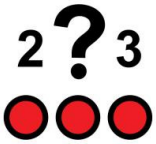

¿CUÁNTOS HAY?

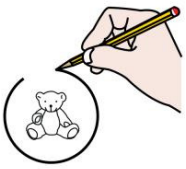

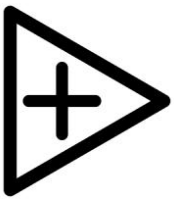

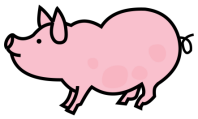

RODEA LOS CERDOS

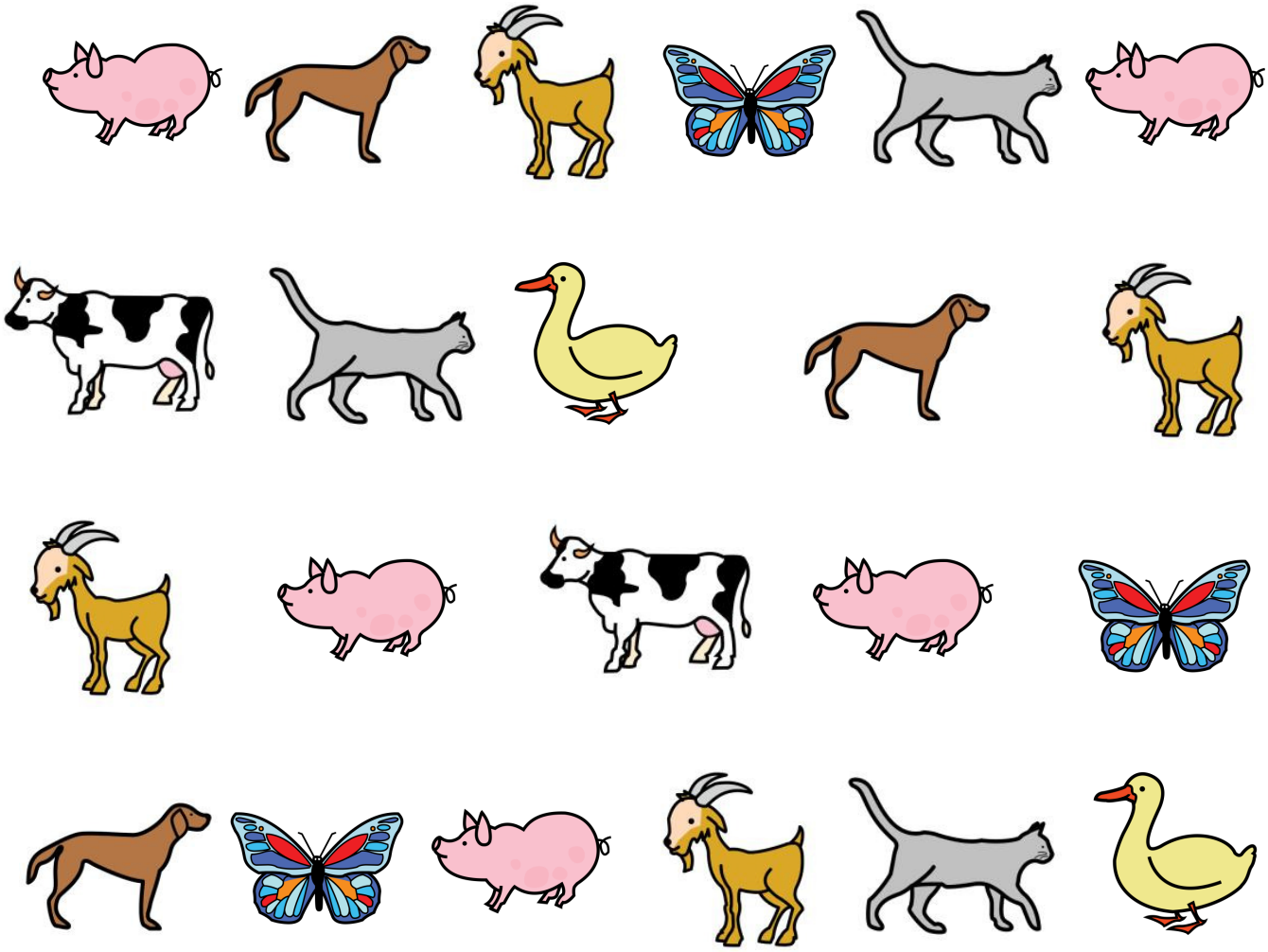

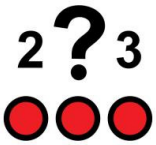

¿CUÁNTOS HAY?

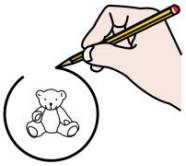

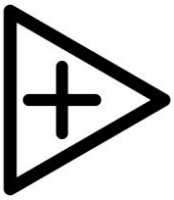

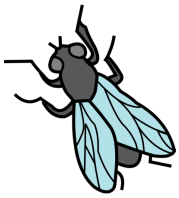

RODEA LAS MOSCAS

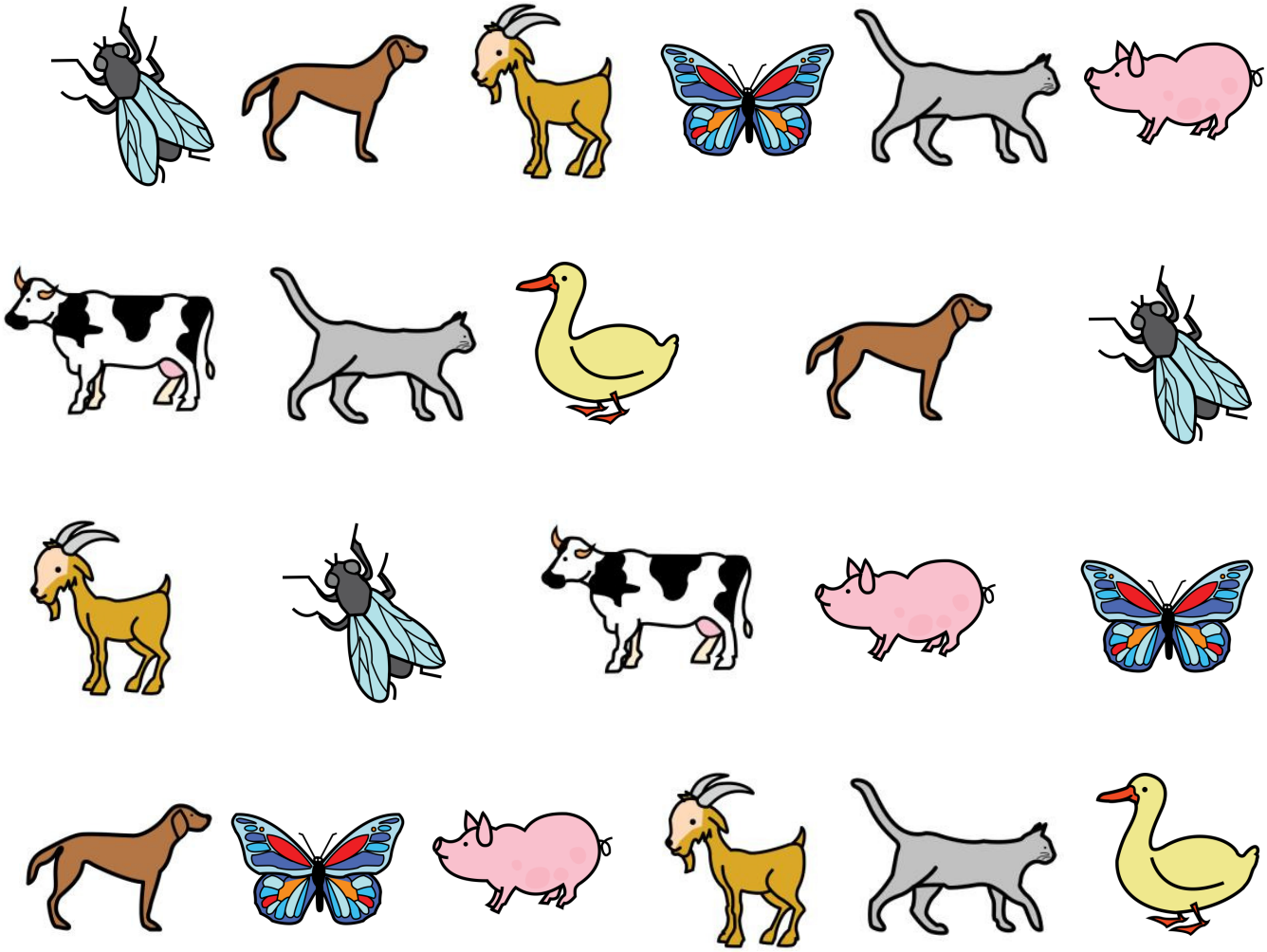

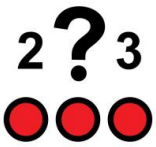

¿CUÁNTOS HAY?

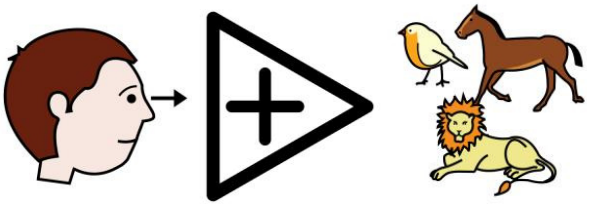

OBSERVA LOS ANIMALES

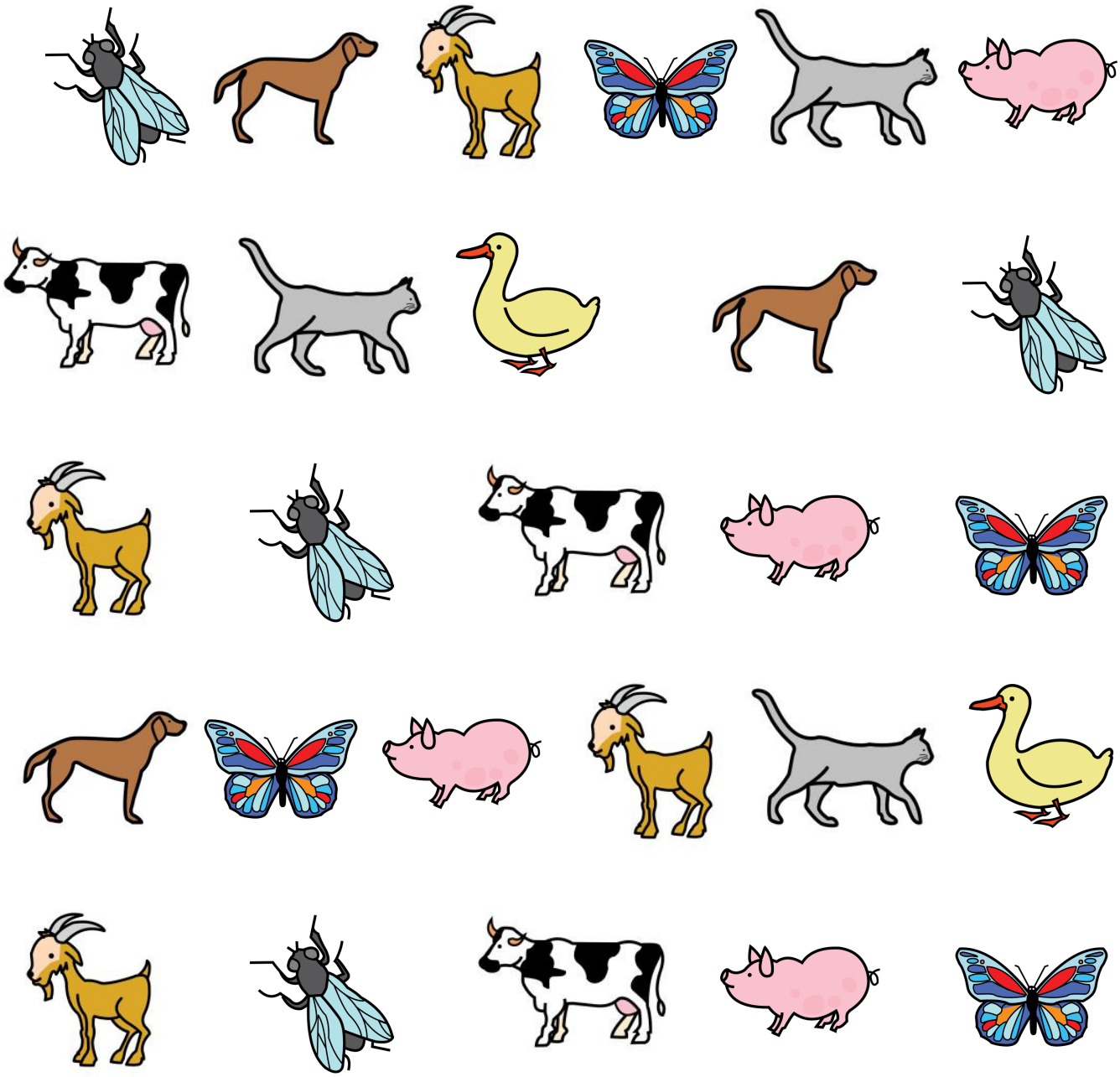

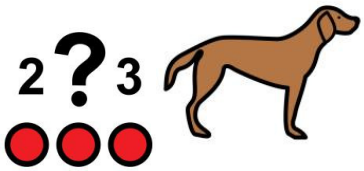

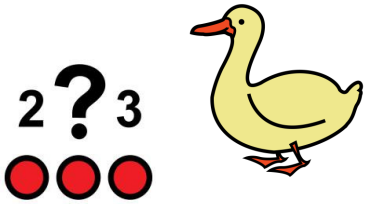

¿CUÁNTOS PERROS HAY?

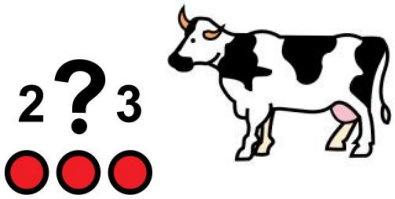

¿CUÁNTOS PATOS HAY?

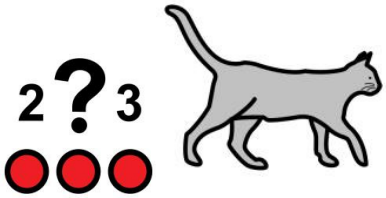

¿CUÁNTAS VACAS HAY?

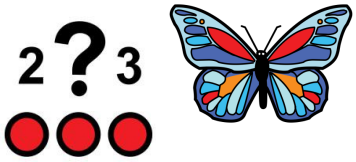

¿CUÁNTOS GATOS HAY?

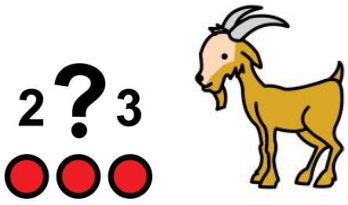

¿CUÁNTAS MARIPOSAS HAY?

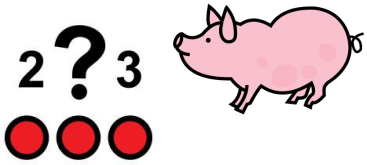

¿CUÁNTAS CABRAS HAY?

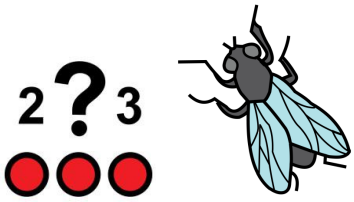

¿CUÁNTOS CERDOS HAY?

¿CUÁNTAS MOSCAS HAY?